Please write clearly in block capitals.

Centre number | | | | | | Candidate number | | | | |

Surname _____

Forename(s) _____

Candidate signature _____
I declare this is my own work.

A-level
PHYSICS

Paper 3
Section B Electronics

Time allowed: The total time for both sections of this paper is 2 hours. You are advised to spend approximately 50 minutes on this section.

Materials
For this paper you must have:
- a pencil and a ruler
- a scientific calculator
- a Data and Formulae Booklet
- a protractor.

Instructions
- Use black ink or black ball-point pen.
- Fill in the boxes at the top of this page.
- Answer **all** questions.
- You must answer the questions in the spaces provided. Do not write outside the box around each page or on blank pages.
- If you need extra space for your answer(s), use the lined pages at the end of this book. Write the question number against your answer(s).
- Do all rough work in this book. Cross through any work you do not want to be marked.
- Show all your working.

Information
- The marks for questions are shown in brackets.
- The maximum mark for this paper is 35.
- You are expected to use a scientific calculator where appropriate.
- A Data and Formulae Booklet is provided as a loose insert.

For Examiner's Use	
Question	Mark
1	
2	
3	
4	
5	
TOTAL	

Do not write outside the box

Section B

Answer **all** questions in this section.

0 1

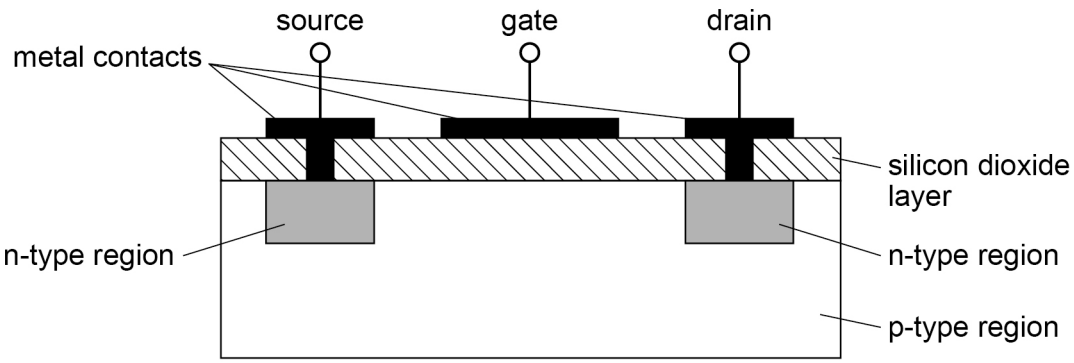

Figure 1

Figure 1 shows a simplified structure of an N-channel enhancement mode MOSFET.

0 1 . 1 State the name of the part shown in this MOSFET structure that causes the input resistance to be very large.

[1 mark]

_____

0 1 . 2 Which terminal of the MOSFET is connected directly to $0\ \mathrm{V}$ when it is used as a simple switch?

Tick (✓) **one** box.

[1 mark]

drain ☐

gate ☐

source ☐

Do not write outside the box

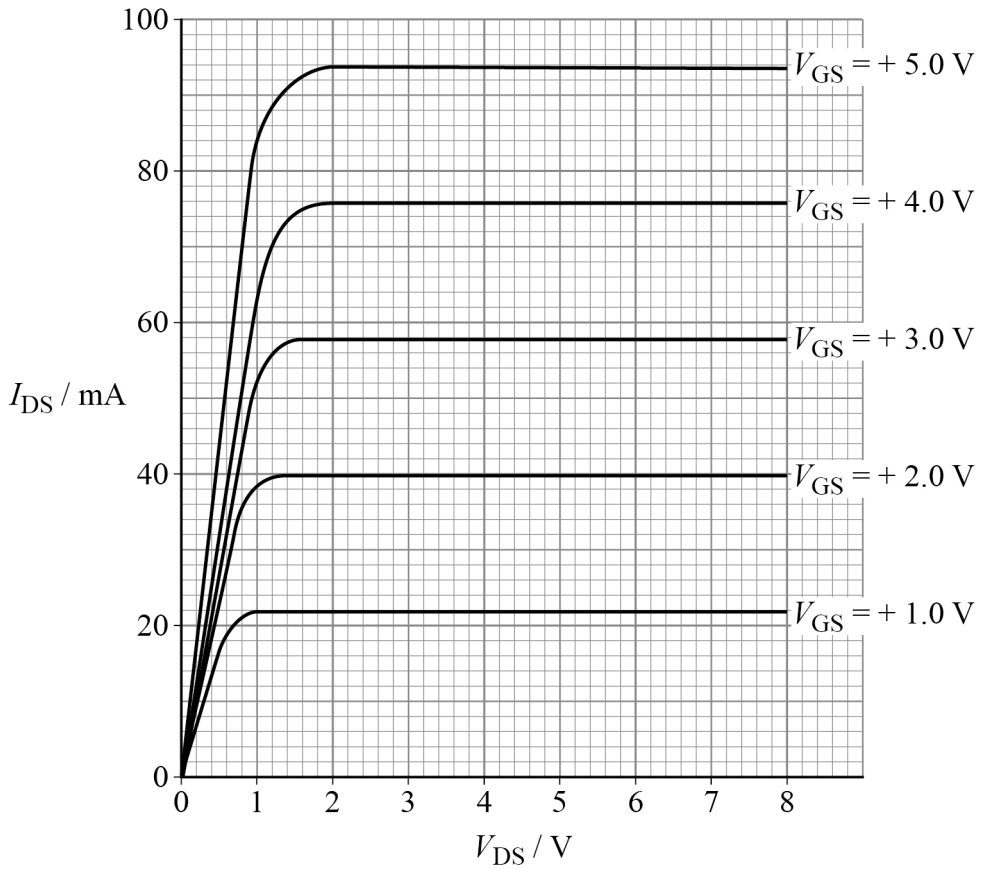

Figure 2

Figure 2 shows how the drain–source current I_{DS} of the MOSFET varies with drain–source voltage V_{DS} for a range of gate–source voltages V_{GS}.

The MOSFET is used as a simple switch in a filament lamp circuit.
The circuit uses power rails of 12 V and 0 V.
The resistance of the lamp is 154 Ω when operating at its full power of 0.65 W.

0 1 . 3 Deduce the minimum value of V_{GS} needed for the lamp to operate at full power.

[2 marks]

V_{GS} = _____ V

Question 1 continues on the next page

Do not write outside the box

0 1 . 4

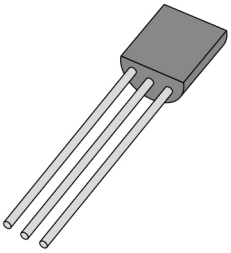

Figure 3

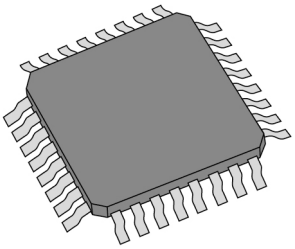

Figure 4

Figure 3 shows an individual MOSFET. The drain–source leakage current I_{DSS} for this MOSFET is about $10\ \text{nA}$.

Figure 4 shows a microchip where millions of MOSFETs are combined to enable complex processes to be carried out on one chip.

A mobile phone has a central processing unit (CPU) which uses a microchip similar to the one in **Figure 4**.

Table 1 shows the technical specification for the mobile phone.

Table 1

Number of transistors in the CPU	8.5×10^9
Battery capacity	$3110\ \text{mA h}$
Phone time available on stand-by from one full charge	≈ 12 hours

A fully charged battery with a capacity of $1\ \text{A h}$ allows $3600\ \text{C}$ of charge to flow through it before it is fully discharged.

Do not write outside the box

The I_{DSS} value for each MOSFET used in the mobile phone CPU must be different from that measured in the individual MOSFET shown in **Figure 3**.

Discuss, using the data provided, the reason for this difference.

[3 marks]

7

Turn over for the next question

Do not write outside the box

0 2

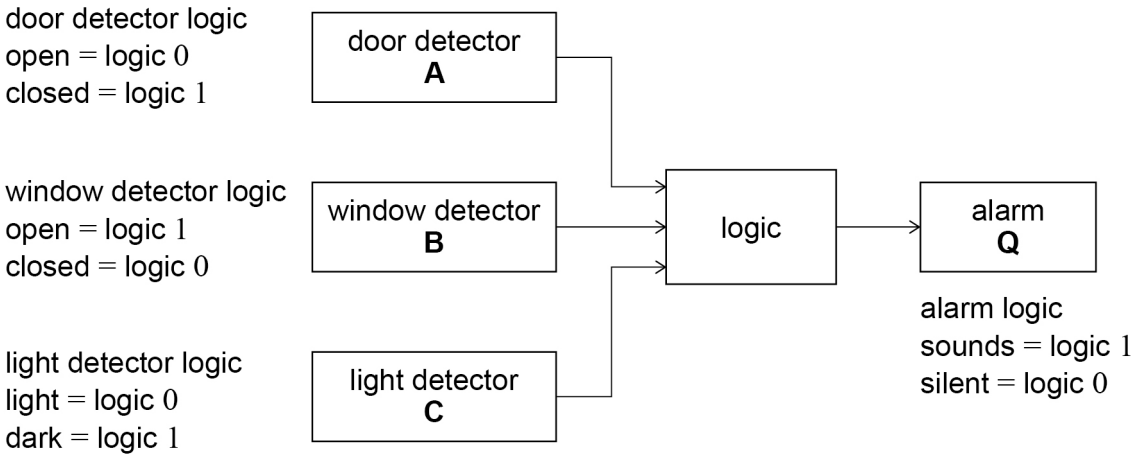

Figure 5

A burglar-alarm system in a house sounds an alarm during the hours of darkness when **one** of the following conditions is met:

- the door is opened
- the window is opened
- both the door and the window are opened.

Figure 5 shows the main burglar-alarm subsystems and the logic status for the inputs and output.

Do not write outside the box

0 2 . 1 **Table 2** is a partially completed truth table for the logic subsystem.

Table 2

Inputs			Output
C	**B**	**A**	**Q**
0	0	0	0
0	0	1	0
0	1	0	0
0	1	1	0
1	0	0	1
1	0	1	
1	1	0	
1	1	1	

Complete **Table 2**.

[1 mark]

Question 2 continues on the next page

Do not write outside the box

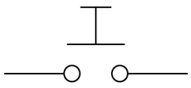

Figure 6

Figure 6 shows the symbol of the push-to-make switch used in the door detector. When the door is closed, the switch button is pushed down onto the contacts. It automatically releases when the door opens.

0 2 . 2

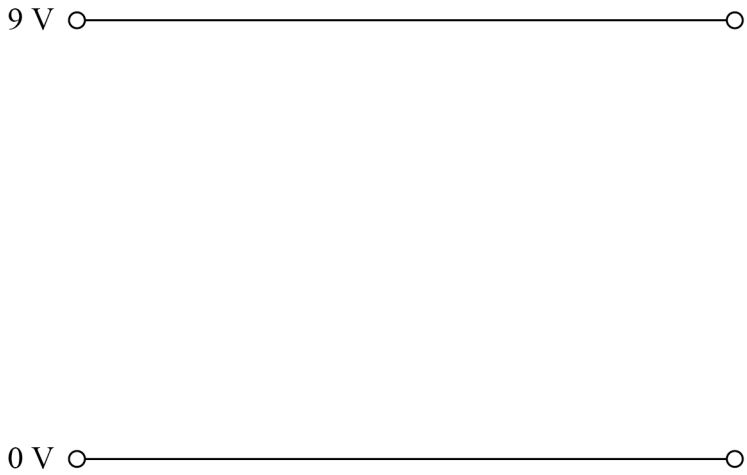

Figure 7

Complete **Figure 7** to show how this switch, together with a $10\ \mathrm{k\Omega}$ resistor, can be connected to create the door detector circuit in **Figure 5**.

Label the output of the circuit with an **X**.

[2 marks]

Do not write outside the box

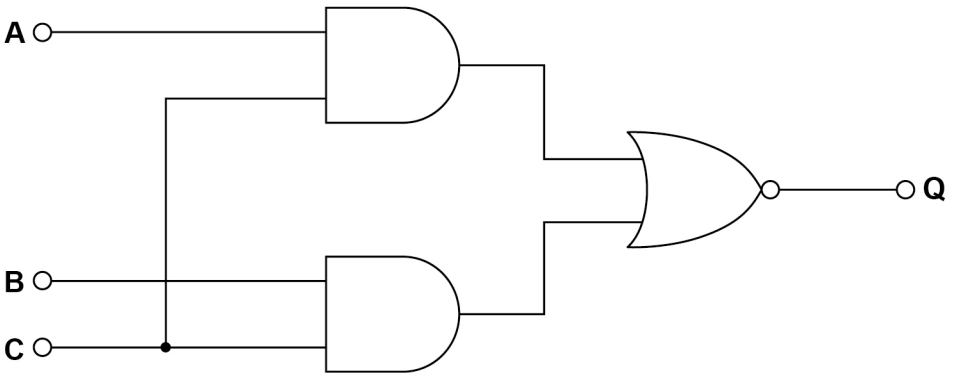

Figure 8

Figure 8 shows a logic circuit for a different alarm system.

0 2 . 3 Write the Boolean algebra expression for **Q** in terms of inputs **A**, **B** and **C**.
In your answer use only AND and NOR operators.

[2 marks]

Q = _____

Question 2 continues on the next page

Do not write outside the box

0 2 . 4

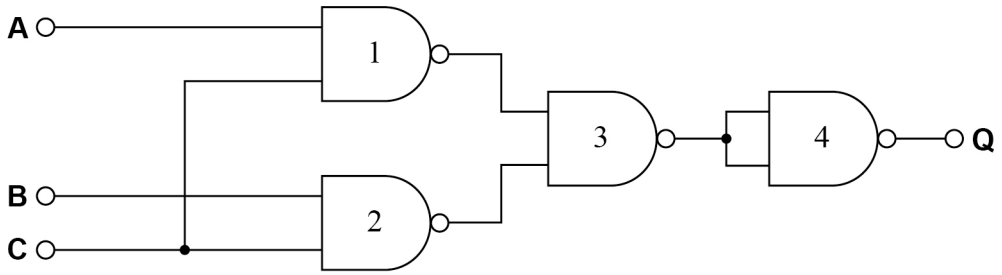

Figure 9

Figure 9 shows a logic circuit that has the same function as the circuit in **Figure 8**. Only one type of gate is used in the circuit in **Figure 9**.

State the logic function performed by gate 4.

[1 mark]

_____

0 2 . 5 Microchips containing two-input logic gates are mass-produced. Each microchip contains four identical logic gates.

A manufacturer of the logic circuit used in the burglar alarm chooses to make the circuit in **Figure 9** rather than that in **Figure 8**.

Suggest why.

[1 mark]

_____

_____

7

Do not write outside the box

Turn over for the next question

DO NOT WRITE ON THIS PAGE
ANSWER IN THE SPACES PROVIDED

Do not write outside the box

0 3

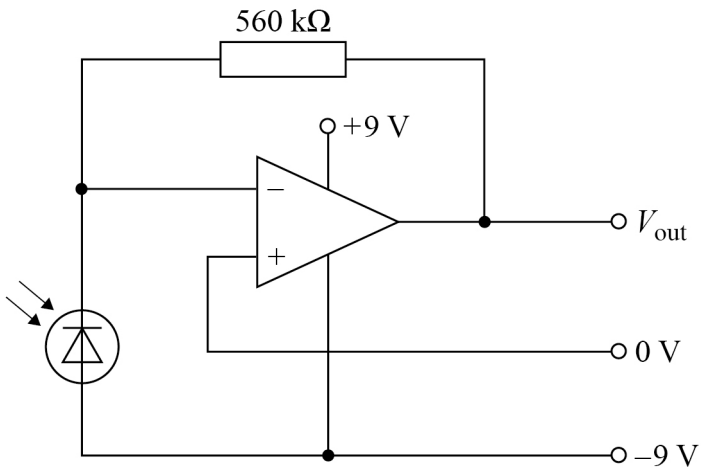

Figure 10

Figure 10 shows the circuit for an infrared detector using a photodiode and an operational amplifier. In this application the operational amplifier uses a feedback resistor to give a voltage signal when the current in the photodiode changes.

0 3 . 1 State the mode in which the photodiode is being used in **Figure 10**.

[1 mark]

_____

0 3 . 2 In the circuit shown in **Figure 10**, there is a current in the photodiode even when there is no light incident on it. This current is called the dark current.

In an optical communication system, the dark current needs to be very small in comparison to the photodiode current.

Explain why.

[1 mark]

_____

_____

Do not write outside the box

The responsivity R_λ of a silicon photodiode is a measure of its sensitivity to light at a given wavelength λ.

R_λ is defined as:

$$R_\lambda = \frac{I_p}{P}$$

where I_p is the current in the photodiode and P is the incident light power at the given wavelength.

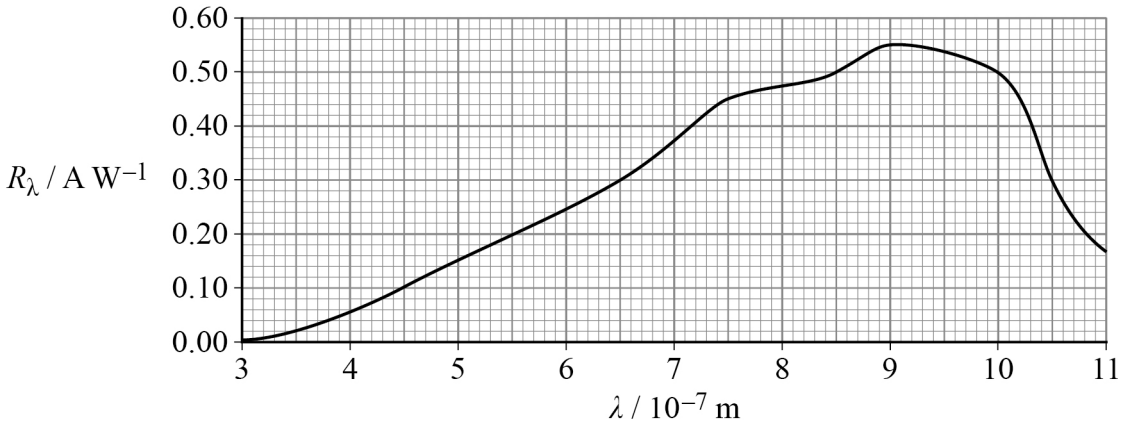

Figure 11

Figure 11 shows the spectral response graph for this photodiode.

0 3 . 3 Monochromatic radiation of wavelength 850 nm and power 4.0 μW is incident on the photodiode in **Figure 10**.

Calculate the output voltage of the detector circuit.

[3 marks]

output voltage = _____ V

Question 3 continues on the next page

Do not write outside the box

0 3 . 4

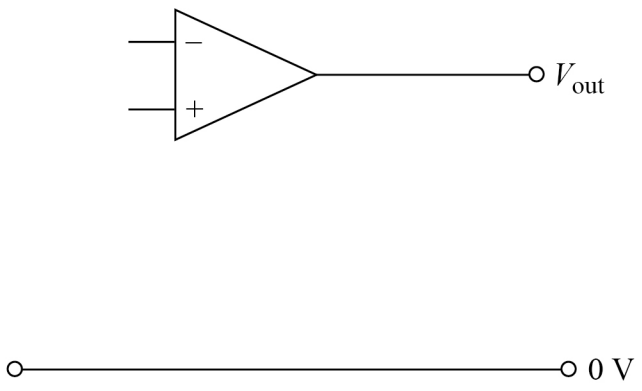

Figure 12

The output from the detector circuit in **Figure 10** needs to be amplified by a factor of $+4$

Complete **Figure 12** to show the amplifier circuit required.

In your completed circuit you should:

- label the input point as $\mathbf{V_{in}}$
- label your diagram with the values of resistance for any resistors used in your circuit. Any resistance values must lie within the range $1\ \text{k}\Omega$ to $100\ \text{k}\Omega$.

Do **not** show the power supplies to the operational amplifier.

[3 marks]

8

Do not write outside the box

0 4 A Johnson decade counter uses a Johnson counter together with decoding logic. This arrangement produces a single logic 1 at a series of outputs Q_0–Q_9 in a continuous sequence.

0 4 . 1 Describe **one** functional difference and **one** functional similarity between how a Johnson decade counter and a BCD counter output their counts.

[2 marks]

functional difference _____

_____

_____

_____

functional similarity _____

_____

_____

_____

Question 4 continues on the next page

Do not write outside the box

0 4 . 2

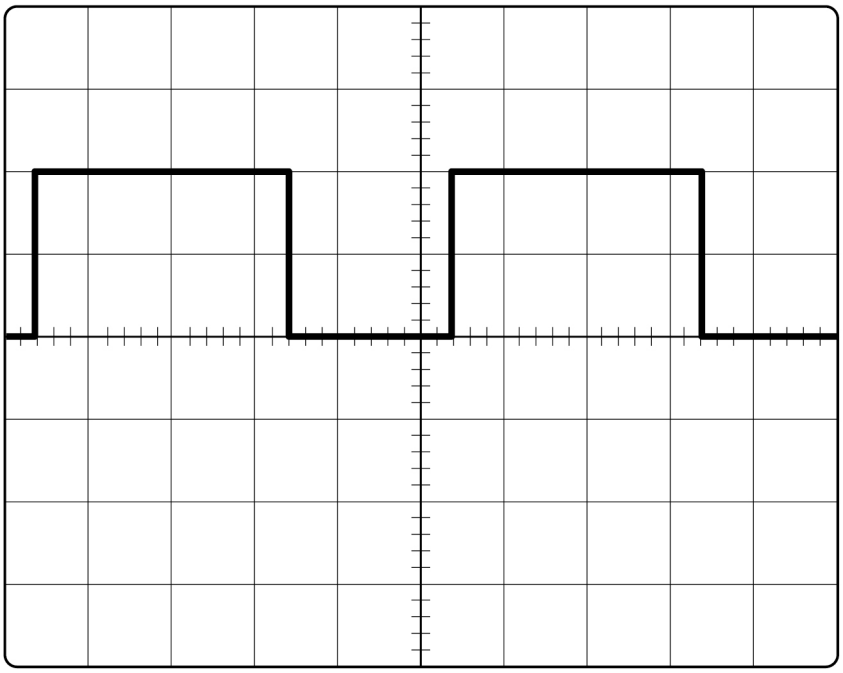

Figure 13

An astable oscillator produces a continuous train of pulses.
Figure 13 shows the display of the pulses on an oscilloscope.

The oscilloscope settings are:

voltage gain = 2 V / division
time-base = 50 μs / division.

Determine the duty cycle and frequency of the signal.

[3 marks]

duty cycle = _____

frequency = _____ kHz

Do not write outside the box

0 4 . 3 The astable is adjusted to produce a 600 Hz test signal.

This signal is applied to the clock input of the BCD counter and to the clock input of the Johnson decade counter.

The outputs of the BCD counter are Q_0, Q_1, Q_2 and Q_3 where Q_0 is the least significant part of the output.
The outputs of the Johnson decade counter are Q_0, Q_1, $Q_2 \ldots Q_9$.

Determine the frequency of the pulses available at Q_2 for each counter.

[2 marks]

BCD counter: frequency of pulses = _____ Hz

Johnson decade counter: frequency of pulses = _____ Hz

7

Turn over for the next question

Do not write outside the box

0 5 **Table 3** shows some communication applications that transmit using different regions of the electromagnetic spectrum.

Table 3

Application	Spectrum region	Typical transmission frequency / MHz
national radio station	longwave	0.198
amateur radio	shortwave	28.2
satellite TV link	microwave	10 700

Explain why each transmission takes the pathway it does from the transmitter to the receiver.

For each of the spectrum regions, you should:

- indicate a frequency range
- refer to the properties of the wave
- name the pathway and outline its properties.

You may use diagrams to help explain your answer.

[6 marks]

Space for diagrams

Do not write outside the box

Turn over ►

Do not write outside the box

END OF QUESTIONS

6

Do not write outside the box

There are no questions printed on this page

DO NOT WRITE ON THIS PAGE
ANSWER IN THE SPACES PROVIDED

Do not write outside the box

Question number	**Additional page, if required.** **Write the question numbers in the left-hand margin.**

Do not write outside the box

Question number	**Additional page, if required.** **Write the question numbers in the left-hand margin.**

Do not write outside the box

Question number	**Additional page, if required.** **Write the question numbers in the left-hand margin.**

Copyright information

For confidentiality purposes, all acknowledgements of third-party copyright material are published in a separate booklet. This booklet is published after each live examination series and is available for free download from www.aqa.org.uk.

Permission to reproduce all copyright material has been applied for. In some cases, efforts to contact copyright-holders may have been unsuccessful and AQA will be happy to rectify any omissions of acknowledgements. If you have any queries please contact the Copyright Team.

Copyright © 2021 AQA and its licensors. All rights reserved.