AQA

Please write clearly in block capitals.

Centre number | | | | | | Candidate number | | | | |

Surname _____

Forename(s) _____

Candidate signature _____
I declare this is my own work.

A-level
PHYSICS

Paper 3
Section B Medical physics

Time allowed: The total time for both sections of this paper is 2 hours. You are advised to spend approximately 50 minutes on this section.

Materials
For this paper you must have:
- a pencil and a ruler
- a scientific calculator
- a Data and Formulae Booklet
- a protractor.

Instructions
- Use black ink or black ball-point pen.
- Fill in the boxes at the top of this page.
- Answer **all** questions.
- You must answer the questions in the spaces provided. Do not write outside the box around each page or on blank pages.
- If you need extra space for your answer(s), use the lined pages at the end of this book. Write the question number against your answer(s).
- Do all rough work in this book. Cross through any work you do not want to be marked.
- Show all your working.

Information
- The marks for questions are shown in brackets.
- The maximum mark for this paper is 35.
- You are expected to use a scientific calculator where appropriate.
- A Data and Formulae Booklet is provided as a loose insert.

For Examiner's Use	
Question	Mark
1	
2	
3	
4	
5	
TOTAL	

Do not write outside the box

Section B

Answer **all** questions in this section.

0 1 A hospital uses the radioactive isotope technetium-99m as a tracer. Technetium-99m is produced using a Molybdenum-Technetium generator on site at the hospital.

0 1 . 1 Explain why the value of the half-life of technetium-99m:

- makes it suitable for use as a tracer
- means that it must be produced in a generator on site.

[4 marks]

0 1 . 2 Technetium-99m emits **only** gamma rays.

Explain why this makes technetium-99m suitable for use as a tracer.

[4 marks]

Do not write outside the box

0 1 . 3

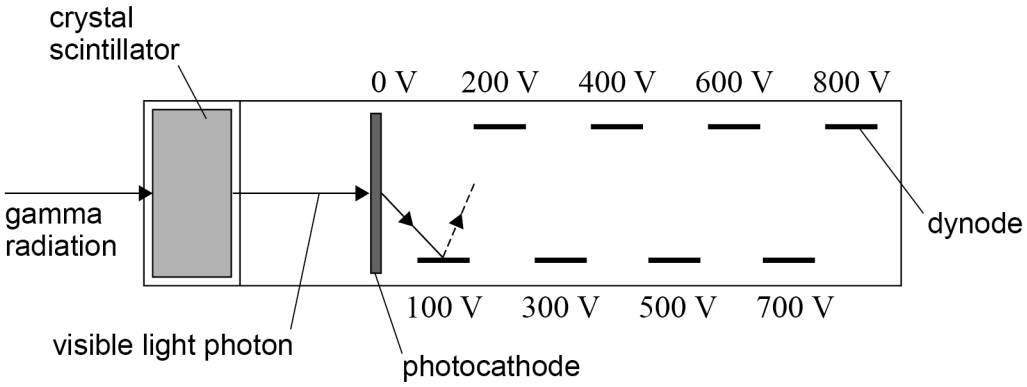

Figure 1

A gamma camera can be used to form images when using a tracer. **Figure 1** shows a photomultiplier tube from a gamma camera.

At the crystal scintillator, each photon of gamma radiation leads to the emission of one visible light photon.

Describe how the current produced by the photocathode is amplified in the photomultiplier tube.

[3 marks]

Question 1 continues on the next page

Do not write outside the box

0 1 . 4 Iodine-131 is a medical tracer that can be detected using a gamma camera.

Iodine-131 has a physical half-life of 8.0 days.

A patient is injected with iodine-131 that has an initial activity of 3.2 GBq. For this patient, the biological half-life is 66 days. For safety reasons, the patient cannot be discharged from hospital until the activity due to the iodine in the patient's body drops to 1.1 GBq.

Determine whether the patient can be safely released from hospital after 10 days.

[4 marks]

15

Do not write outside the box

0 2

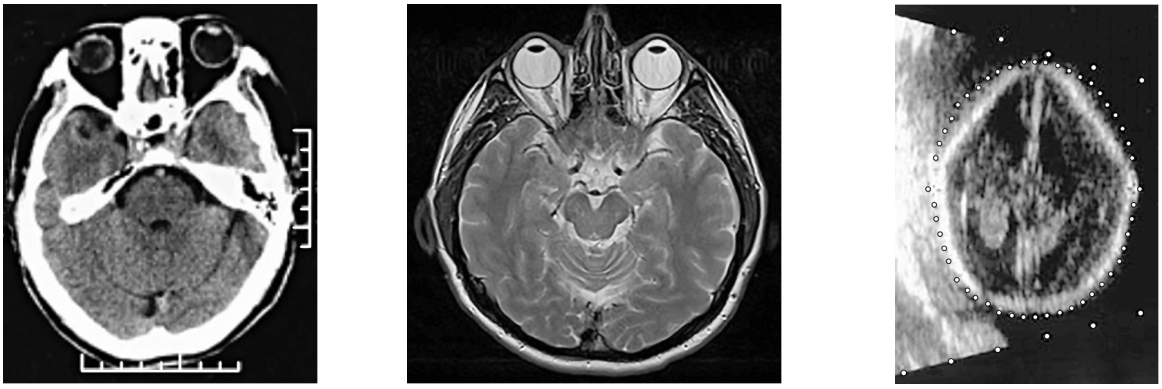

Figure 2

A **B** **C**

Figure 2 shows scanned images of three different human heads.
Each image used **one** of the following scanning techniques:

- magnetic resonance (MR)
- CT
- ultrasound
- PET.

Identify the scanning technique used for each image.
Go on to explain how the features of each image enabled you to identify the type of scan.

[4 marks]

A: Scanning technique _____

Explanation _____

_____

_____

B: Scanning technique _____

Explanation _____

_____

_____

C: Scanning technique _____

Explanation _____

_____

_____

4

Do not write outside the box

0 3 . 1 A point source of sound has a power of 17 W.

Calculate, in dB, the intensity level at a distance of 12 m from the source.

[3 marks]

intensity level = _____ dB

0 3 . 2 The frequency of a sound is increased from 3.0 kHz to 8.0 kHz with no change in intensity.

One change in the sound perceived by a person with normal hearing is an increase in pitch.

Explain **one** other change to the sound perceived by the person as the frequency is increased from 3.0 kHz.

[2 marks]

_____

_____

_____

_____

_____

_____

5

Do not write outside the box

Turn over for the next question

DO NOT WRITE ON THIS PAGE
ANSWER IN THE SPACES PROVIDED

Do not write outside the box

0 4

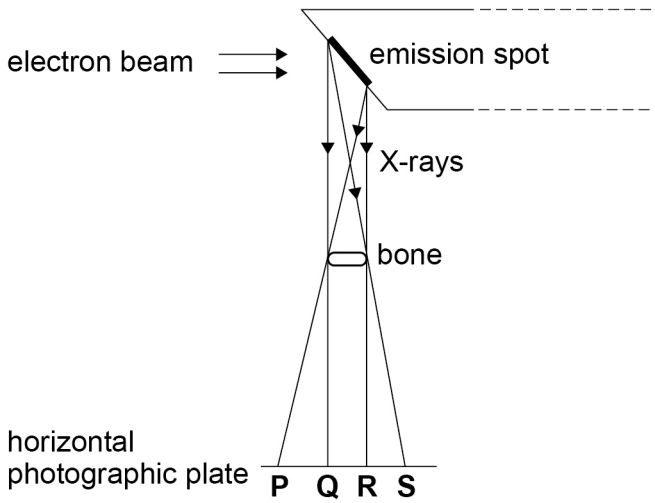

Figure 3

In an X-ray machine, X-rays are emitted from an emission spot on a tungsten target.

Figure 3 shows how a total shadow is produced in the region **QR** where no X-rays from any part of the emission spot can reach the photographic plate. Partial shadows are formed in regions **PQ** and **RS** where X-rays from only part of the emission spot can reach the plate.

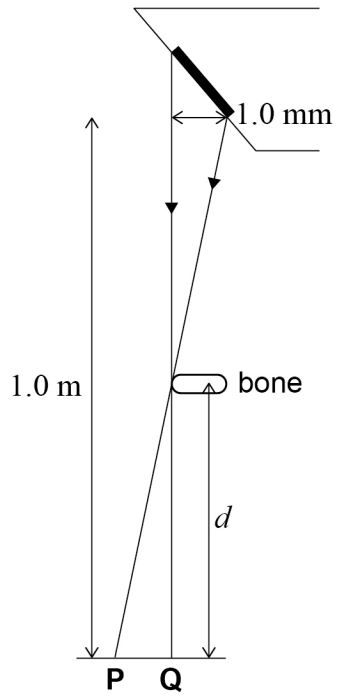

Figure 4

Figure 4 shows detail of the formation of edges of the partial shadow **PQ**.
The bottom of the emission spot is $1.0\ \mathrm{m}$ vertically above the plate.
The horizontal distance across the beam is $1.0\ \mathrm{mm}$ at the bottom of the emission spot.

not to scale

Do not write outside the box

0 4 . 1 To produce a sharp image of a bone, the partial shadow in region **PQ** must be no more than $0.10\ \mathrm{mm}$ wide.

Calculate the maximum distance d between a bone and the plate.

[2 marks]

$d =$ _____ m

0 4 . 2 Discuss whether an X-ray image of a chest or an X-ray image of a hand is likely to be sharper when exposed to the same X-ray source.

[2 marks]

_____

_____

_____

_____

_____

_____

4

Turn over for the next question

Do not write outside the box

0 5 . 1 Which would be a correct lens prescription for a person with hypermetropia and astigmatism?

Tick (✓) **one** box.

[1 mark]

−2.00	+0.50	75	☐
+2.00	−0.50	75	☐
−2.00	+0.50	255	☐
+2.00	−0.50	255	☐

0 5 . 2 A student views an object **O** and cannot see it clearly unaided.
The student is diagnosed with myopia and is prescribed a suitable correcting lens.
Using the correcting lens, an intermediate image is formed that can be viewed clearly by the student.

The student states that she can see **O** more clearly because the intermediate image is enlarged.

Discuss the validity of the student's statement.
In your answer you should:

- describe how myopia affects vision
- draw a labelled ray diagram of the correcting lens, showing how the intermediate image of **O** is formed
- explain how the correcting lens enables the student to see clearly.

[6 marks]

Space for diagram

Do not write outside the box

END OF QUESTIONS

7

Do not write outside the box

There are no questions printed on this page

DO NOT WRITE ON THIS PAGE
ANSWER IN THE SPACES PROVIDED

Do not write outside the box

Question number	**Additional page, if required.** **Write the question numbers in the left-hand margin.**

Do not write outside the box

Question number	Additional page, if required. Write the question numbers in the left-hand margin.

Do not write outside the box

Question number	**Additional page, if required.** **Write the question numbers in the left-hand margin.**

Do not write outside the box

There are no questions printed on this page

DO NOT WRITE ON THIS PAGE
ANSWER IN THE SPACES PROVIDED

Copyright information

For confidentiality purposes, all acknowledgements of third-party copyright material are published in a separate booklet. This booklet is published after each live examination series and is available for free download from www.aqa.org.uk.

Permission to reproduce all copyright material has been applied for. In some cases, efforts to contact copyright-holders may have been unsuccessful and AQA will be happy to rectify any omissions of acknowledgements. If you have any queries please contact the Copyright Team.

Copyright © 2021 AQA and its licensors. All rights reserved.